Read all slides to answer questions

6 REGIONS OF ARKANSAS

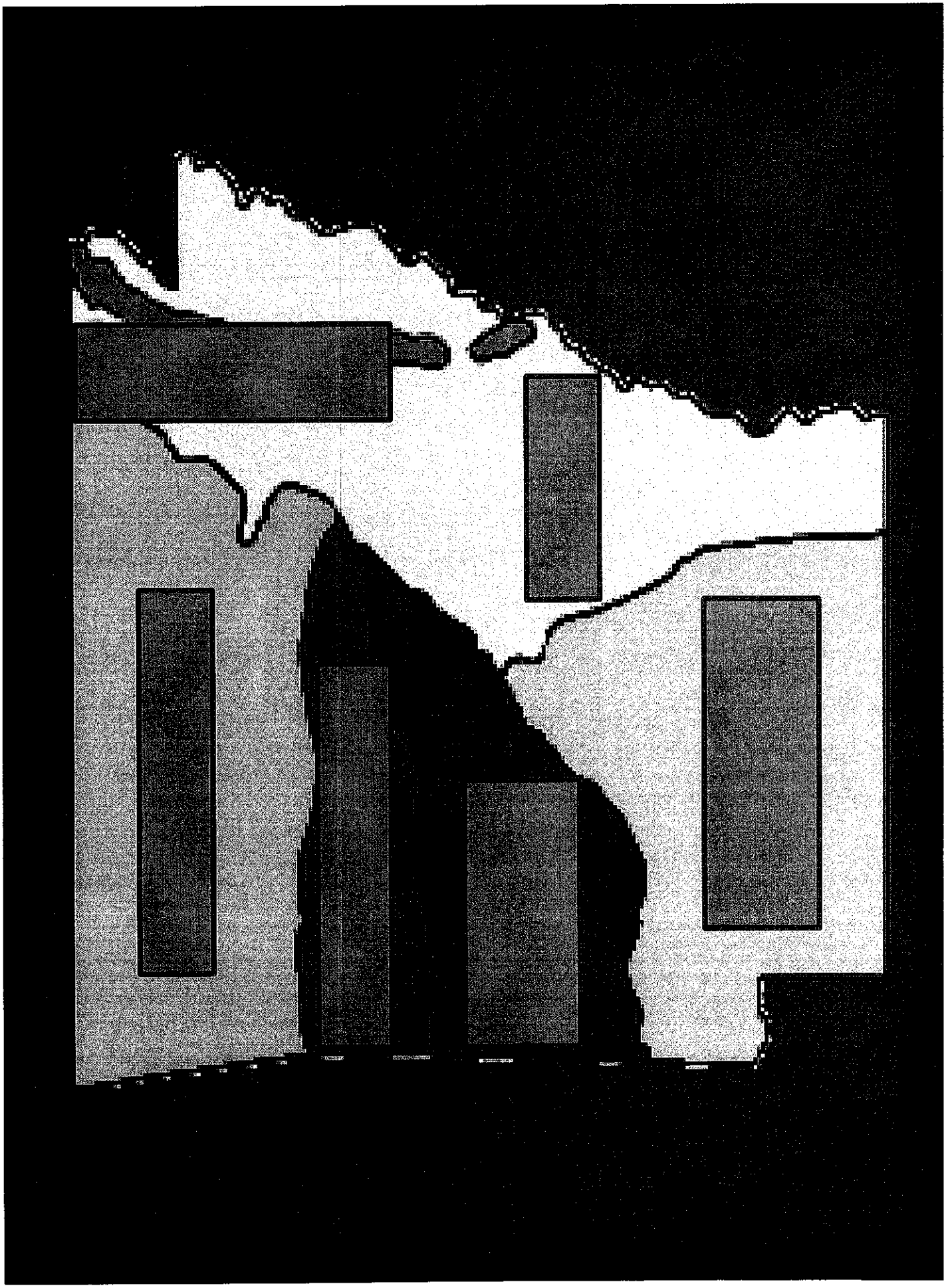

The Natural State

Green

OZARK MOUNTAINS

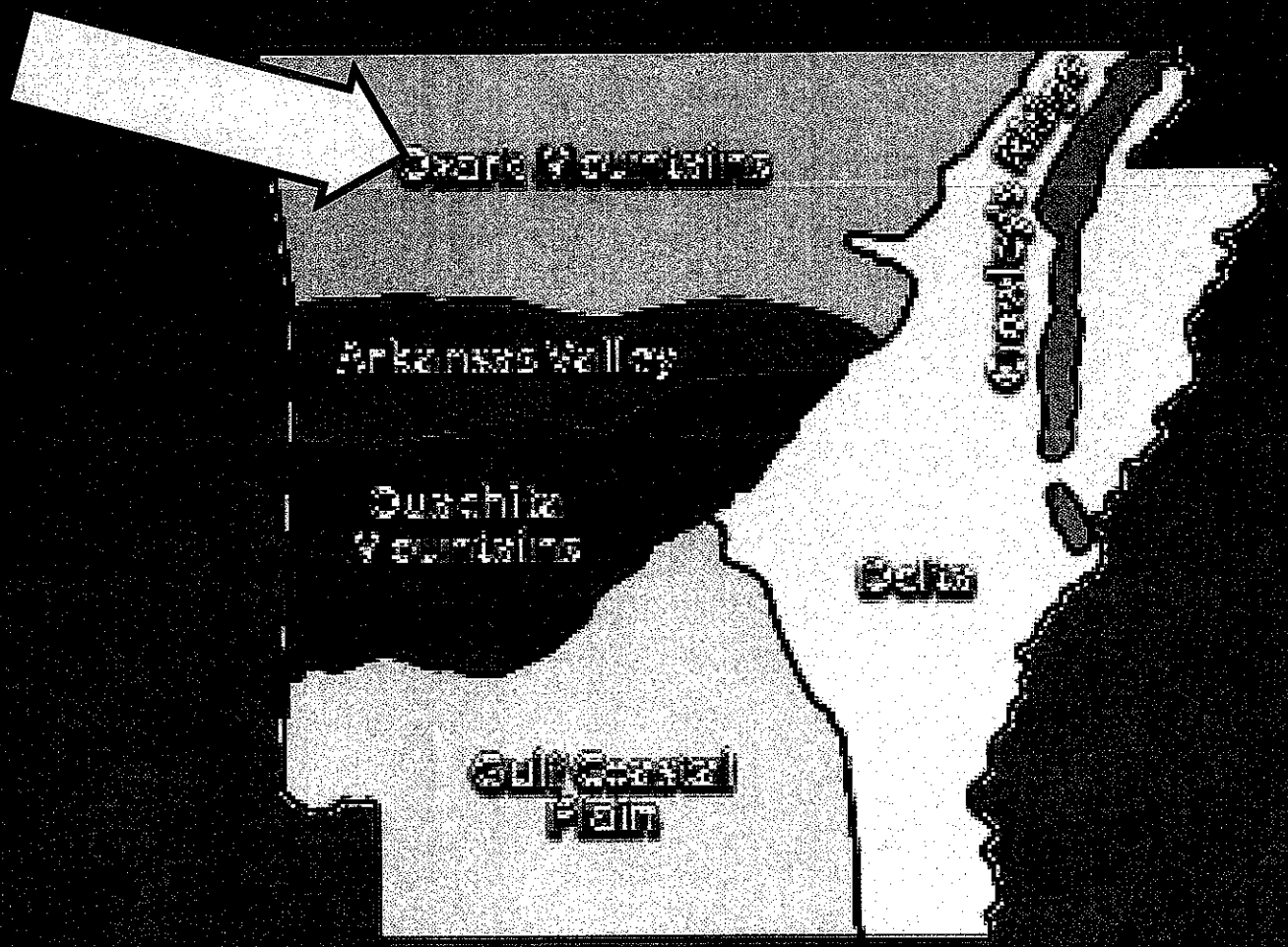

OZARK MOUNTAINS

- In the HIGHLAND REGION
- LARGEST Highland region
- Mammoth Springs (one of the largest springs in the world)
- Has many caves

Mammoth Springs, Arkansas

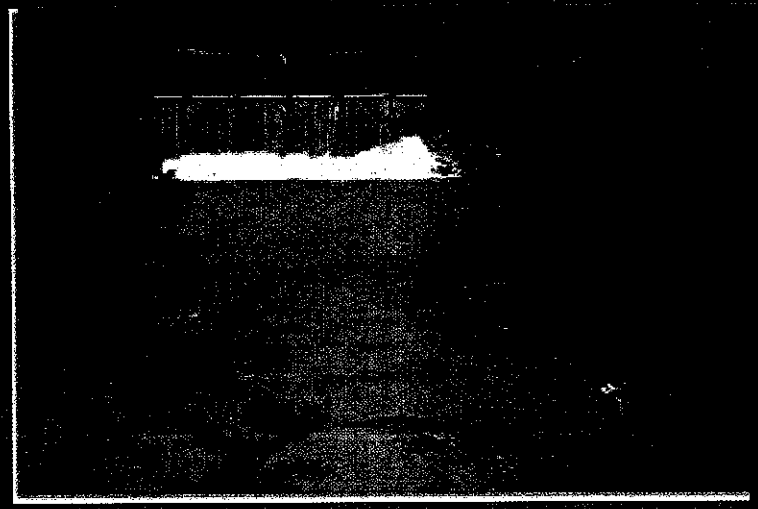

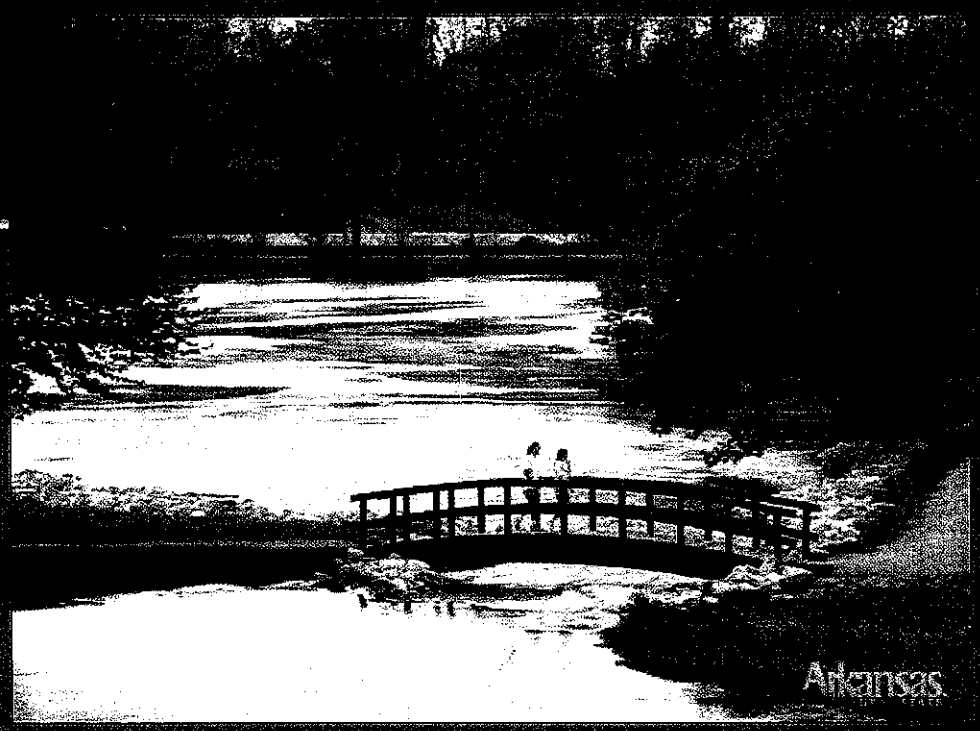

Ozark Mountains

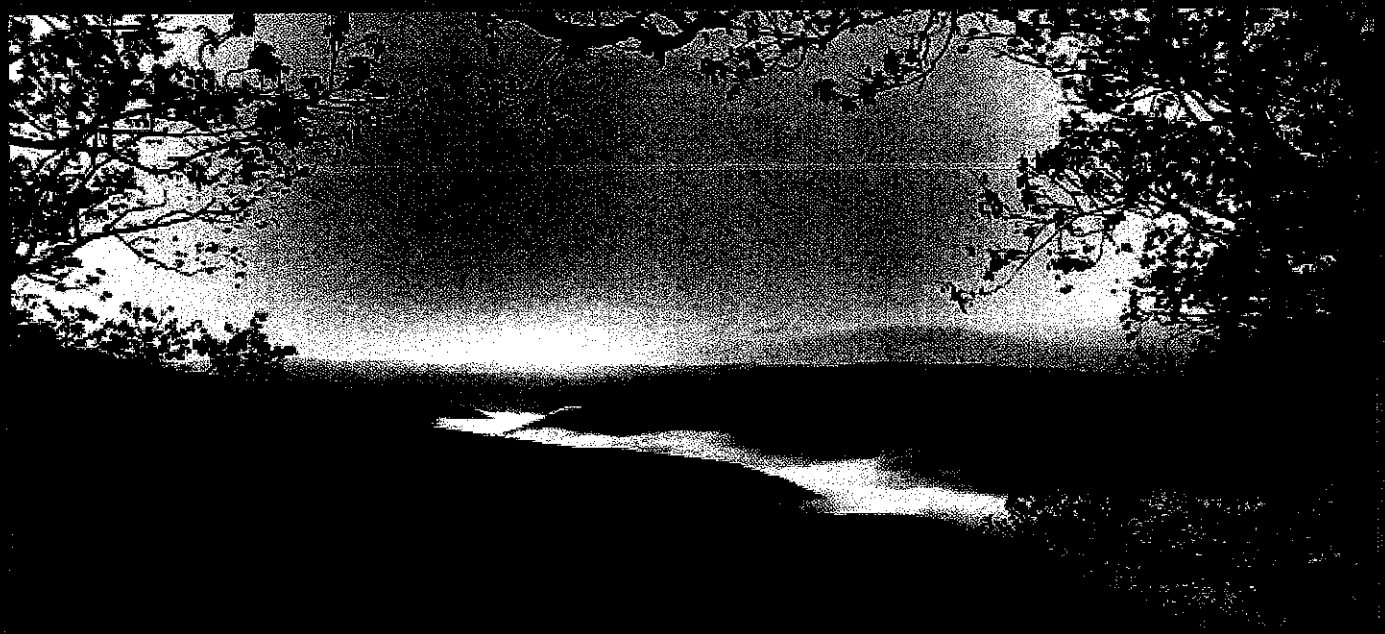

Caves

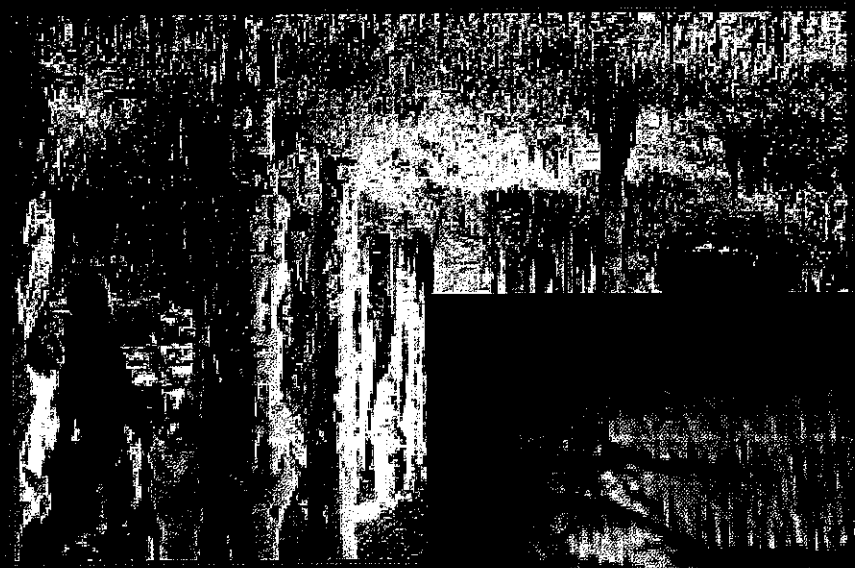

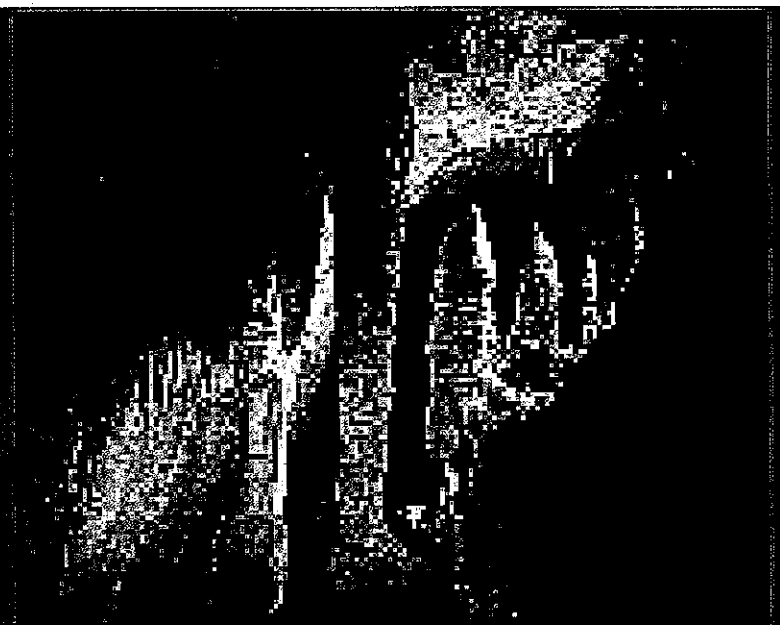

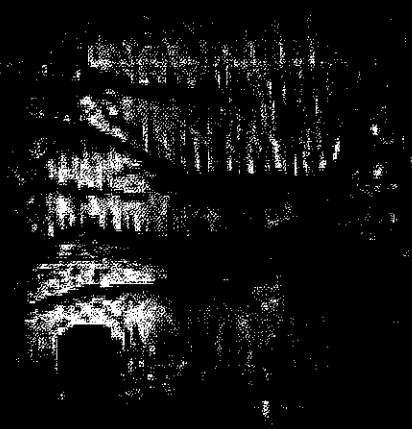

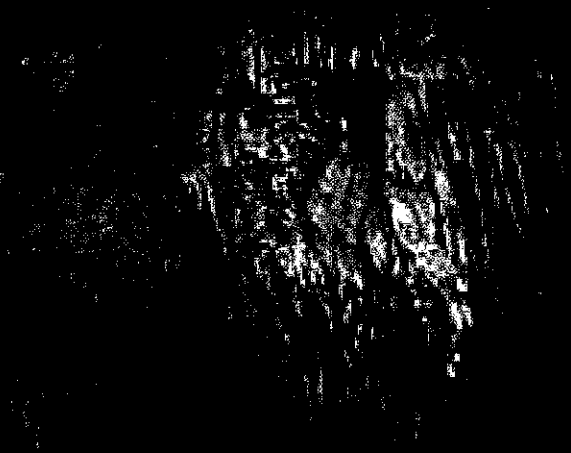

Arkansas River Valley

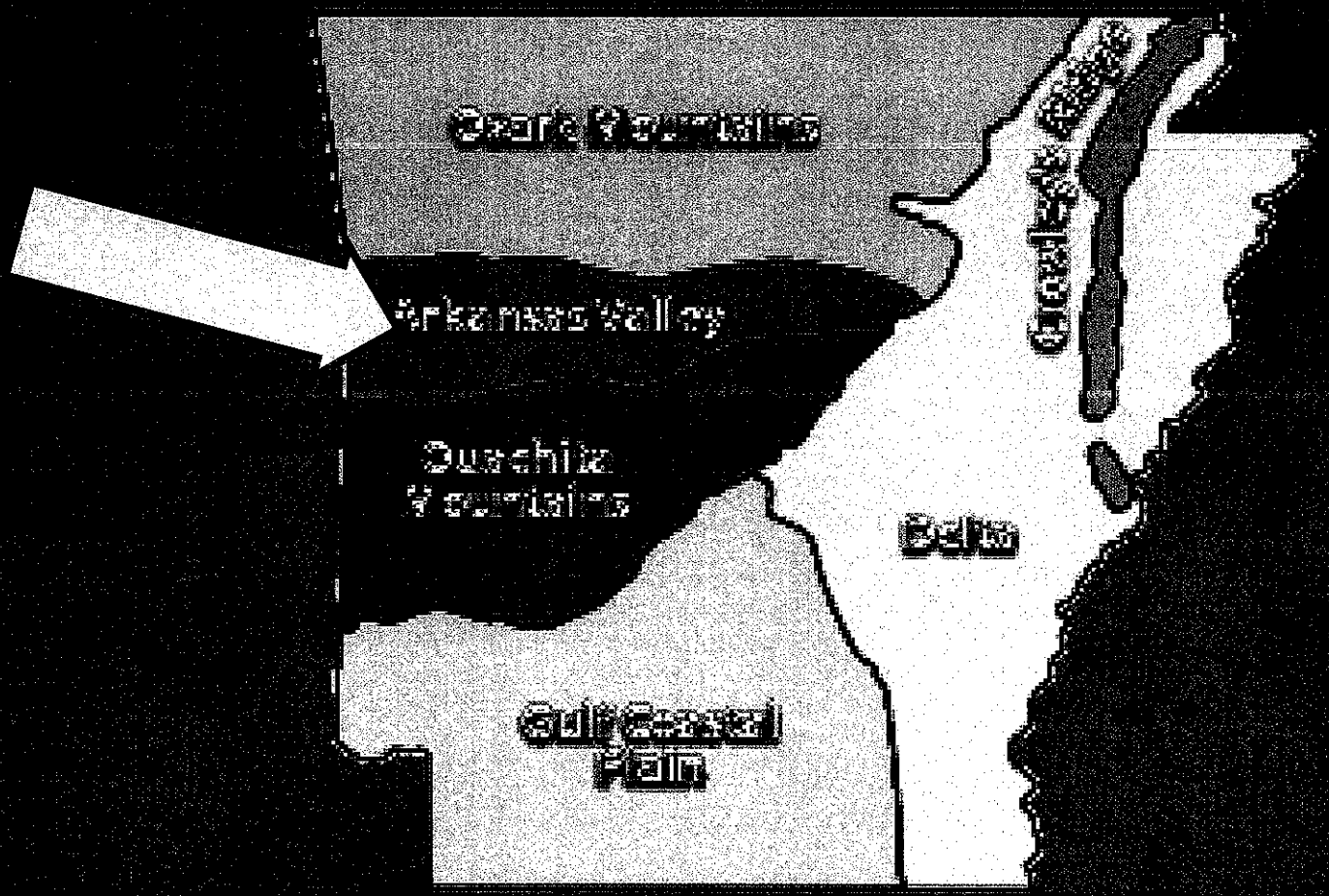

Arkansas River Valley

- In the HIGHLAND region
- This region was shaped by the state's longest river—the ARKANSAS RIVER
- Mount Magazine is in this region
- Mount Magazine is the state's highest Mountain

Arkansas River

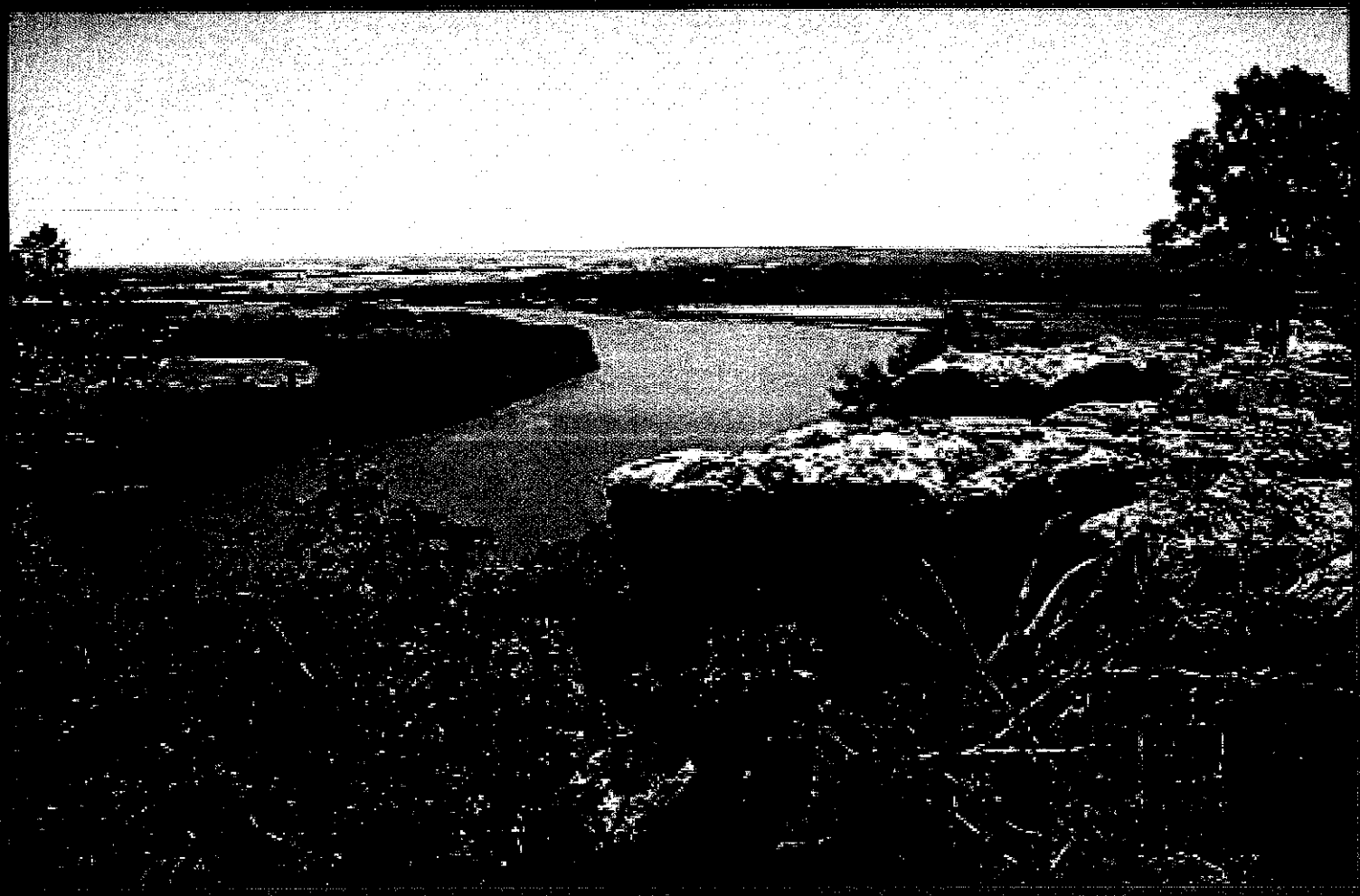

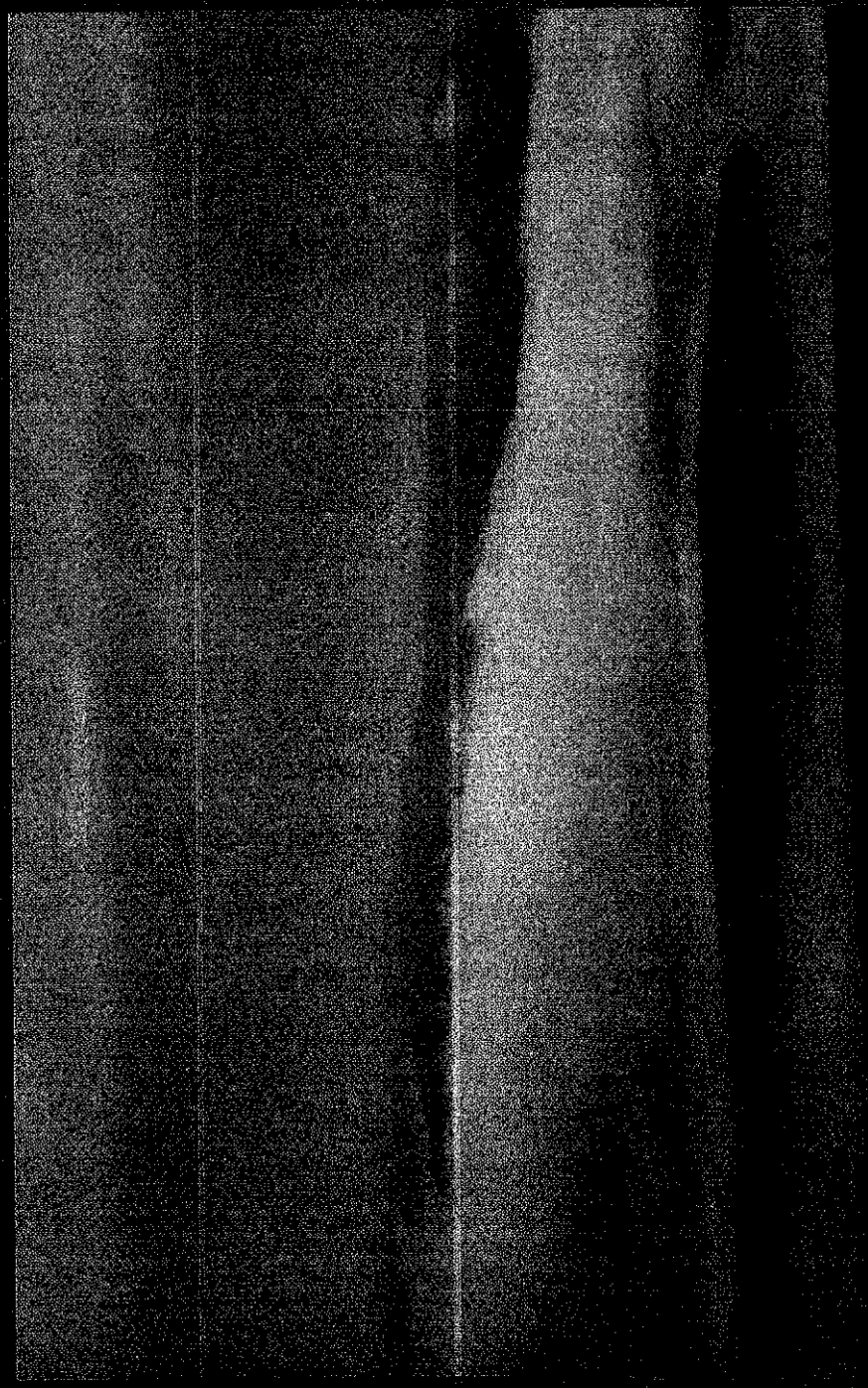

Mount Magazine: Island in the Sky

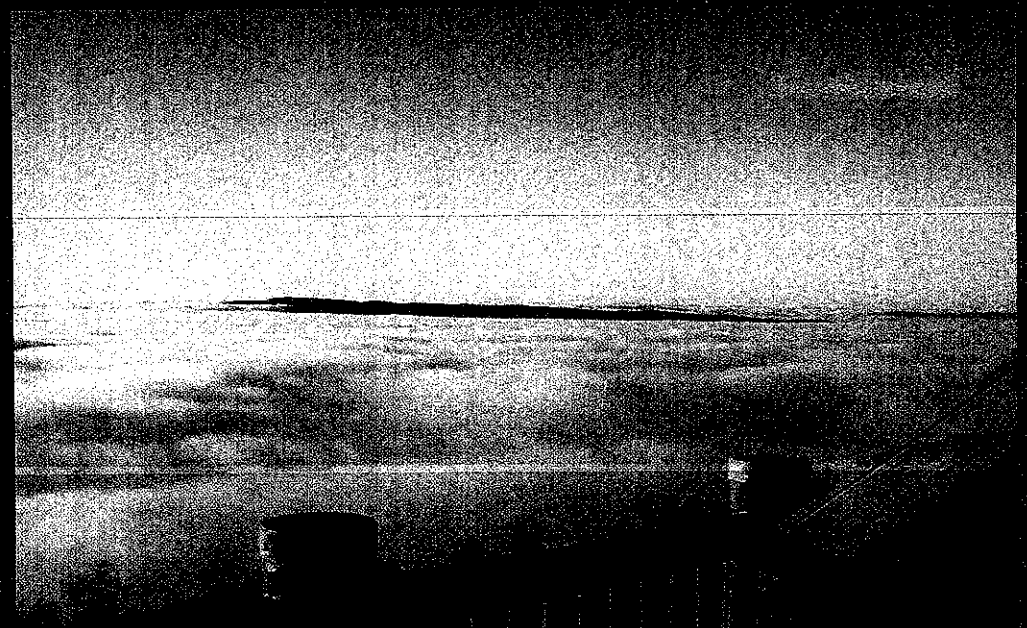

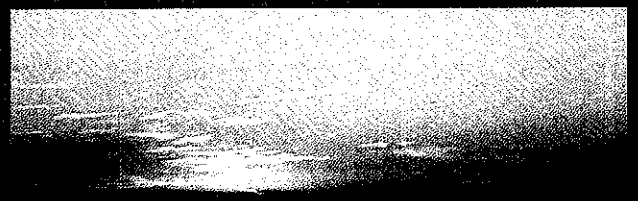

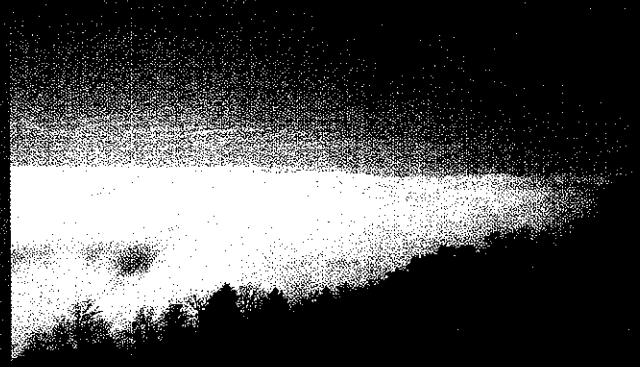

Highest Point in Arkansas

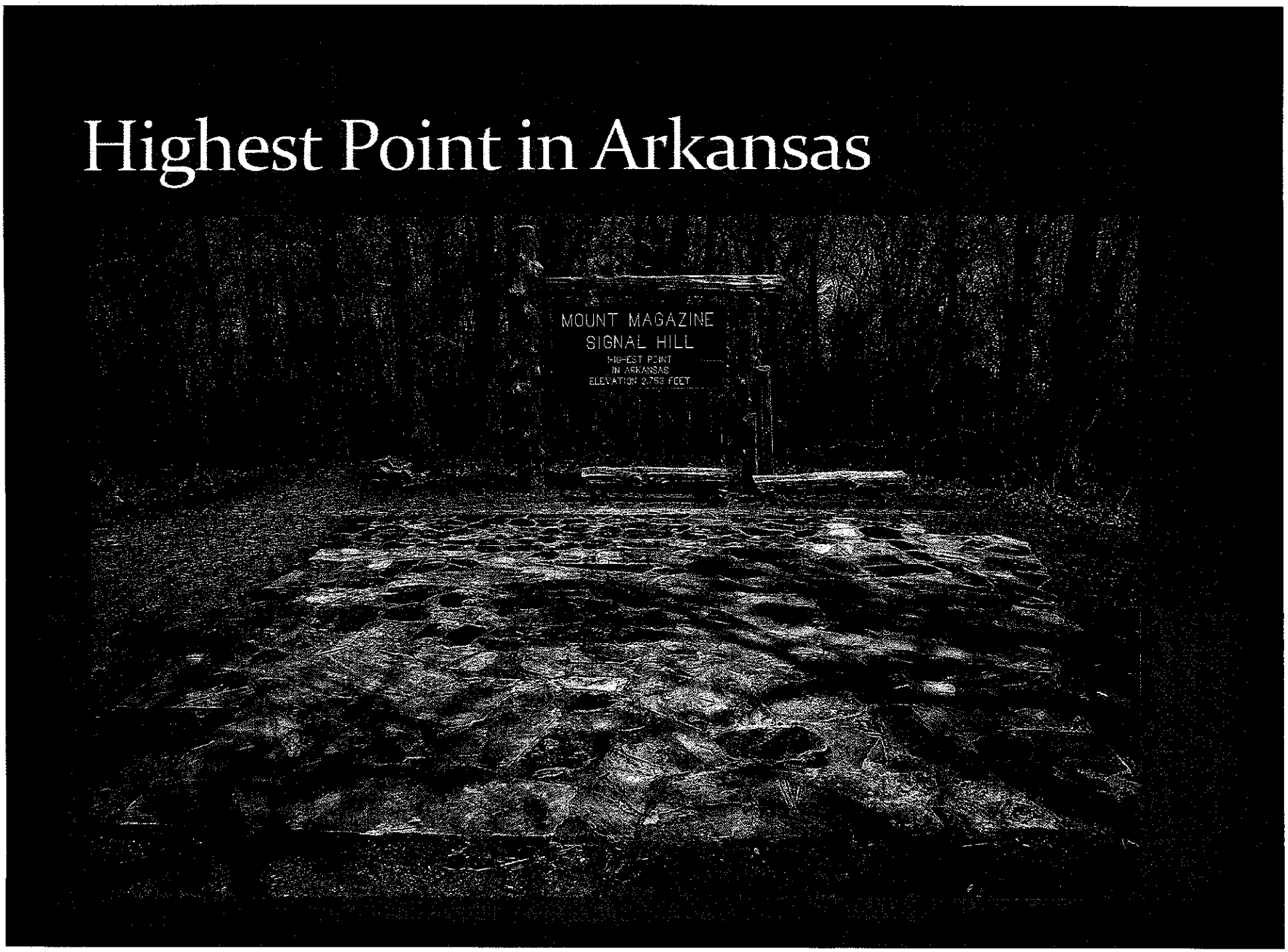

2,753 ft above Sea Level

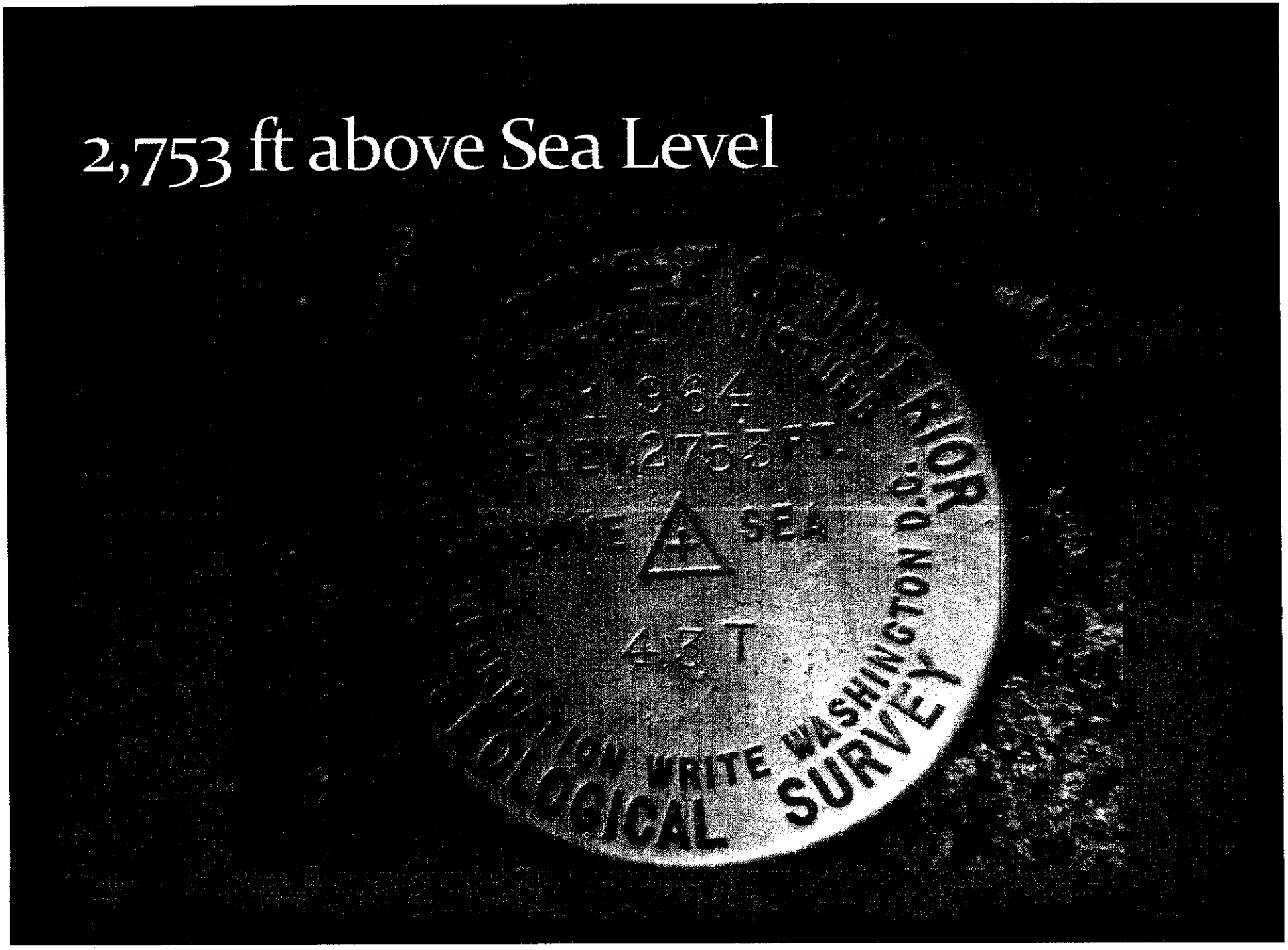

Ouachita Mountain Region

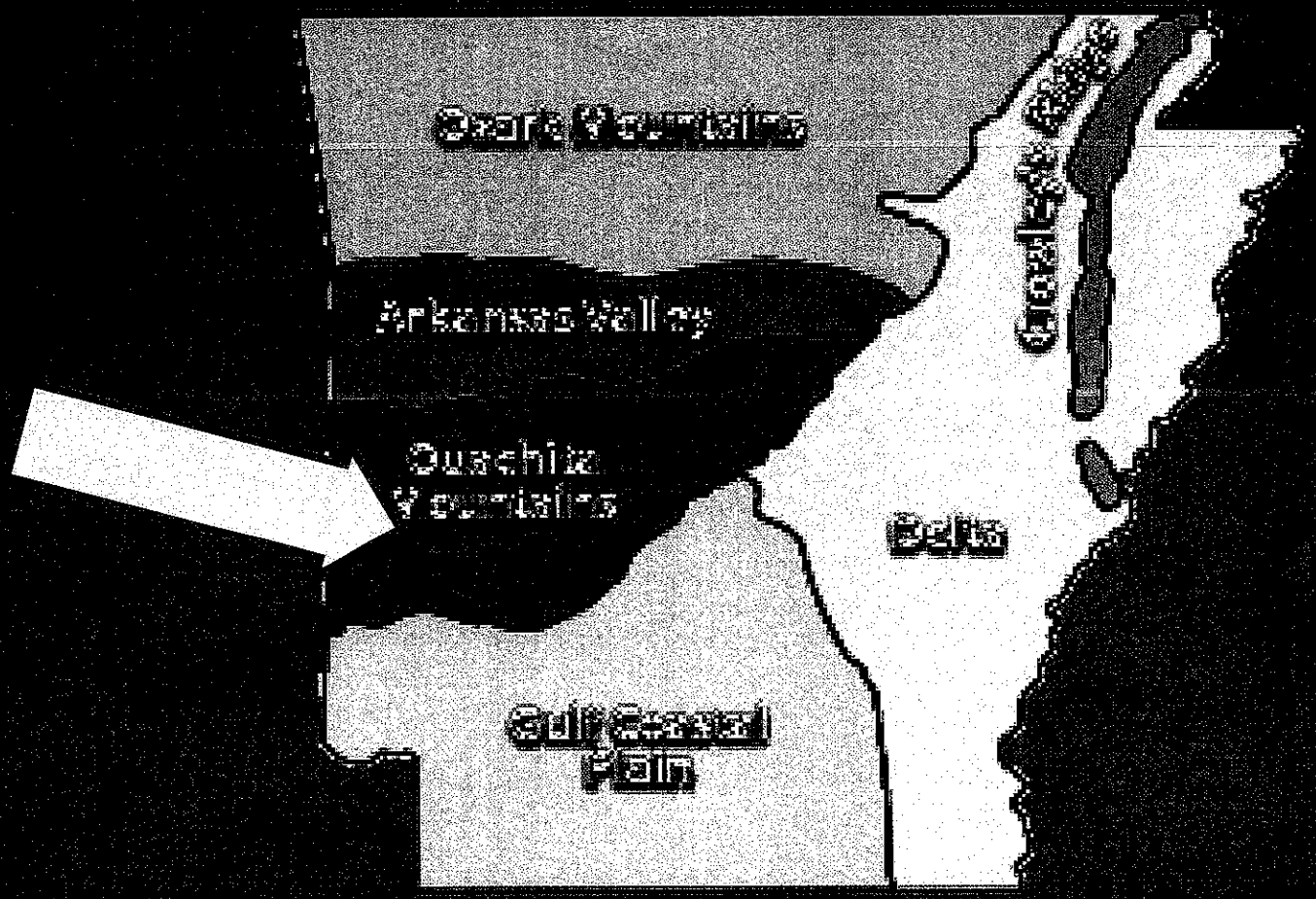

Ouachita Mountain Region

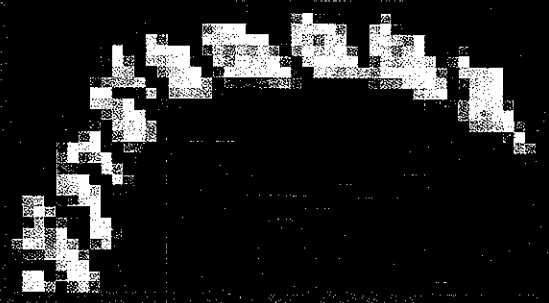

- In the Highland Region
- These mountains run EAST-to-WEST
- Covered in Pine trees
- Has Hot Springs National Park

Hot Springs National Park

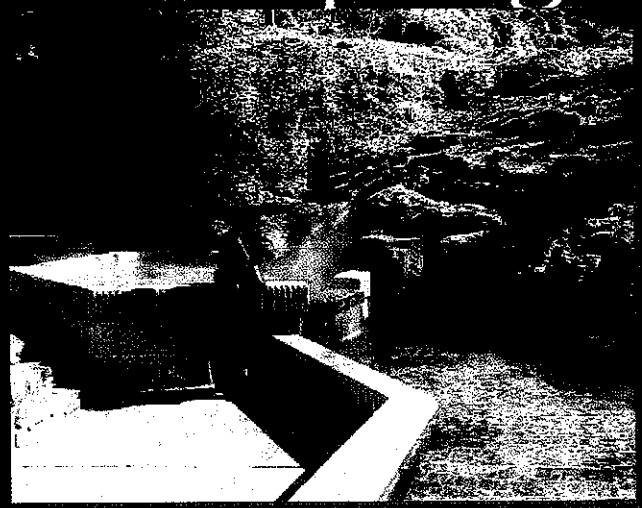

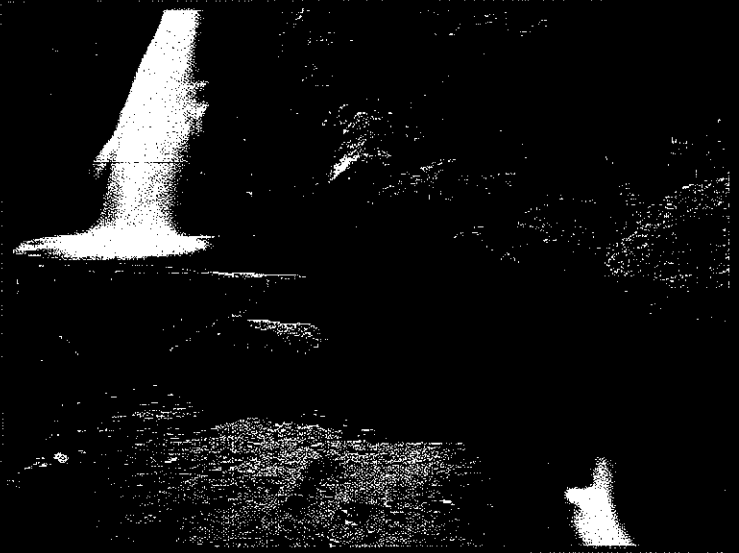

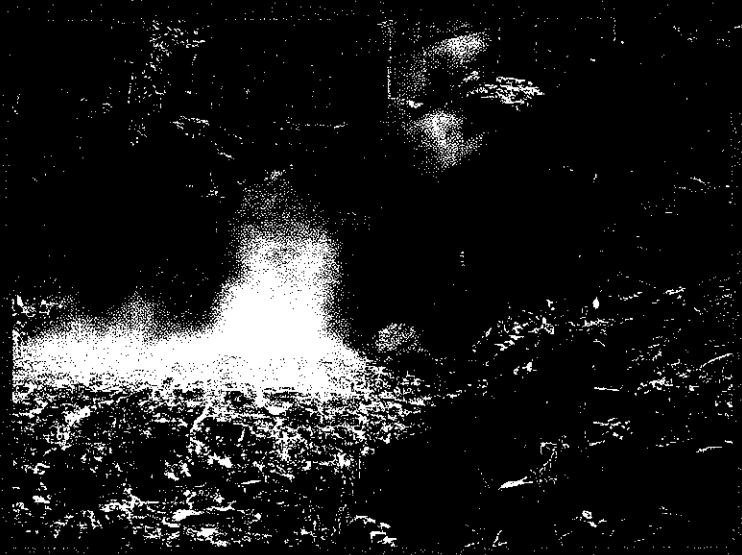

Loblolly Pines

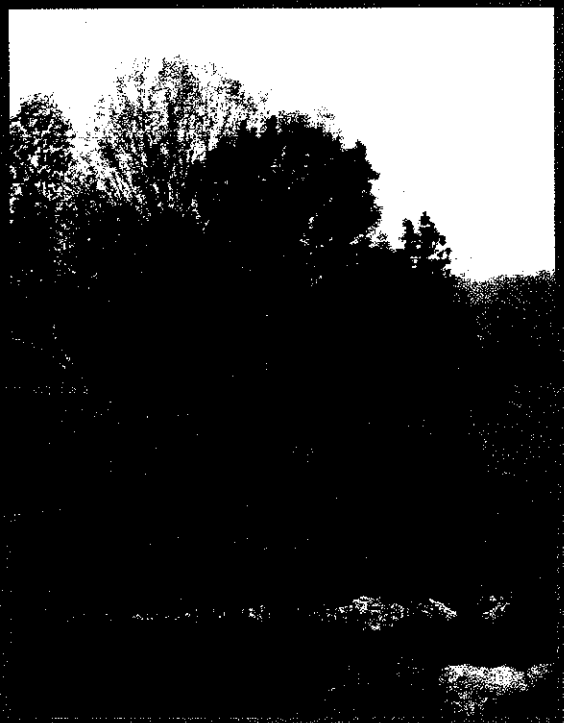

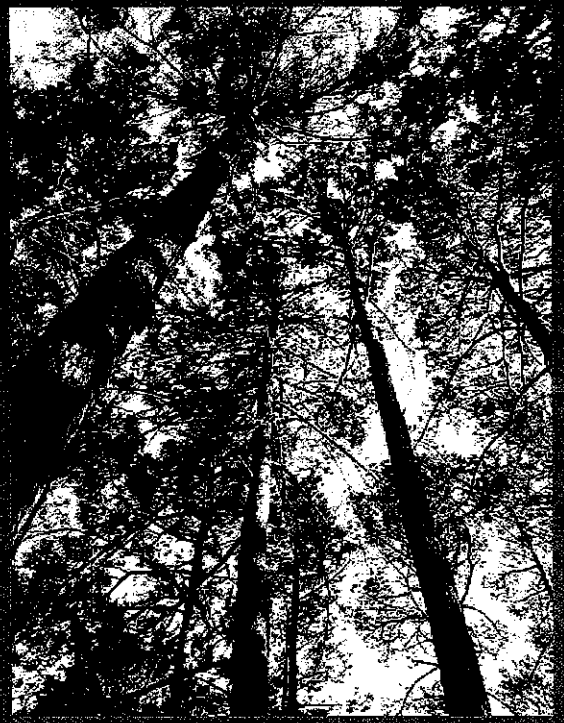

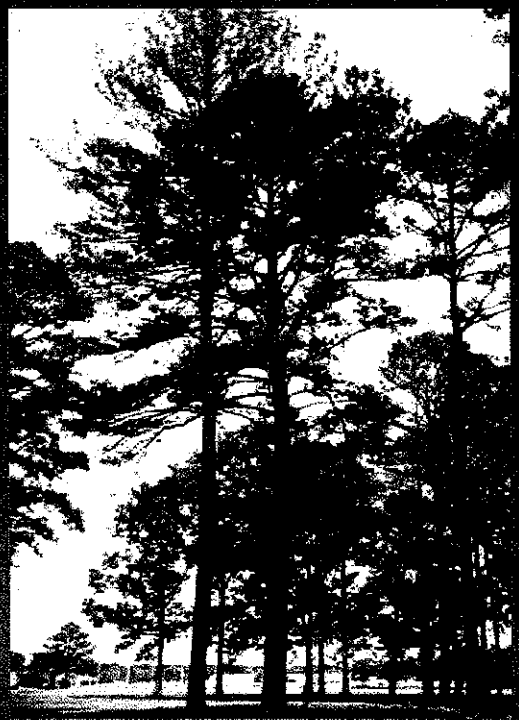

Delta (Mississippi Alluvial Plains)

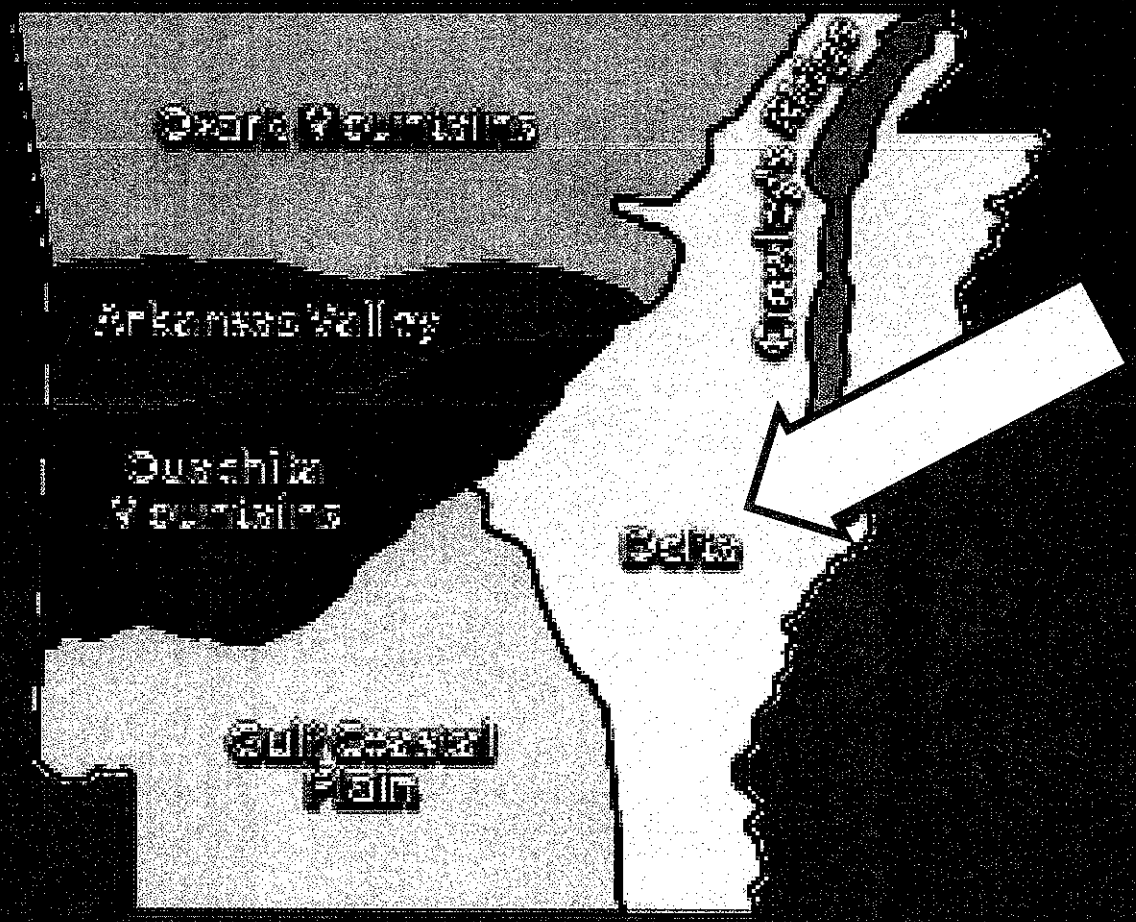

Delta (Mississippi Alluvial Plain)

- In the lowland regions
- Largest Region in Arkansas
- Has some of the most fertile soil in the country
- Lots of farms

Delta

- The Arkansas Delta is a flat landscape of rich alluvial soils formed by repeated flooding of the adjacent Mississippi.

Crowley's Ridge

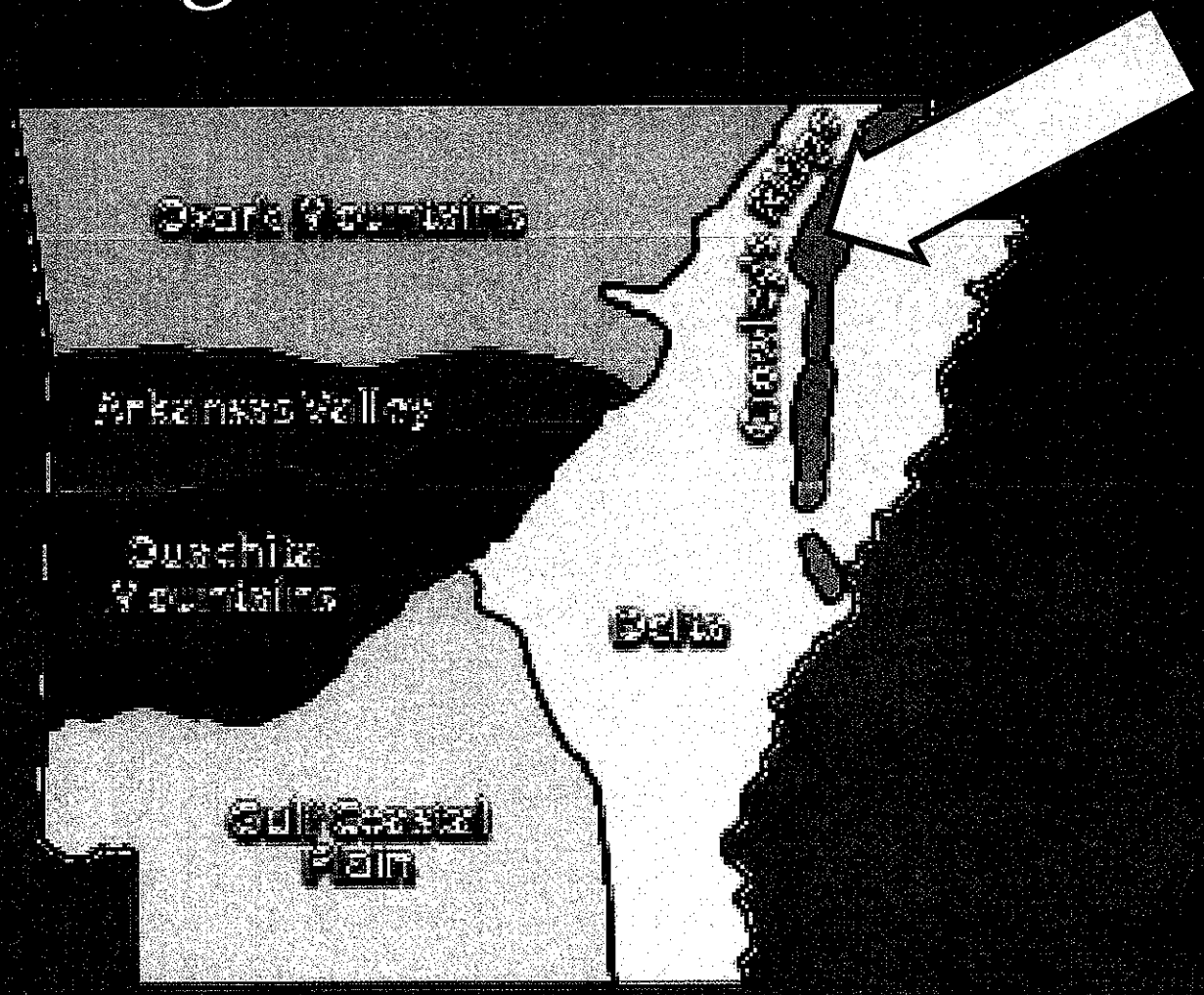

Crowley's Ridge

- In the lowland region
- Narrow stretch of hills running 200 ft above surrounding plain
- Smallest region in Arkansas

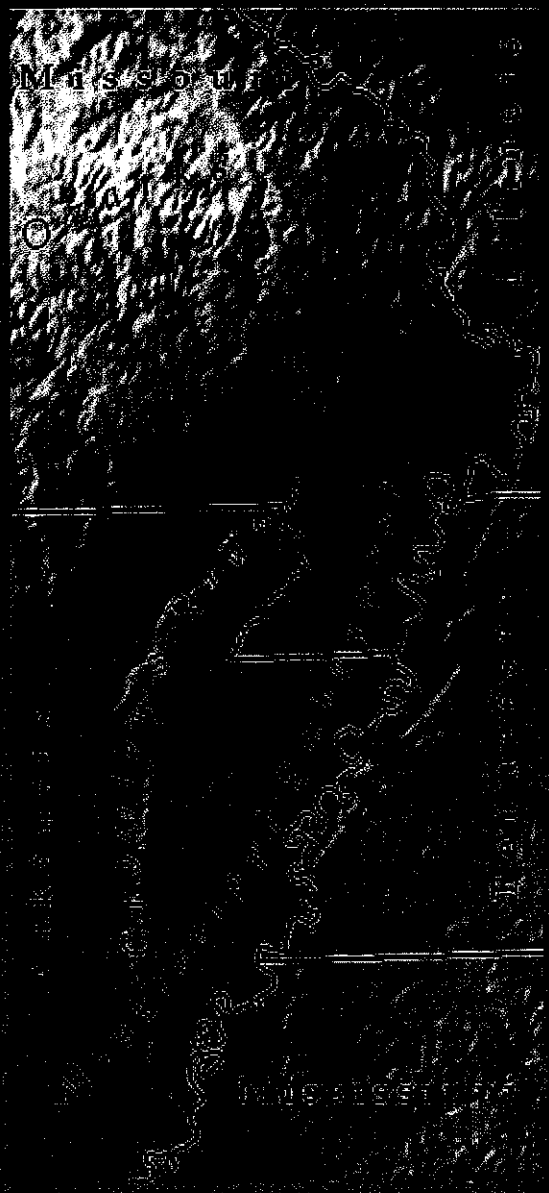

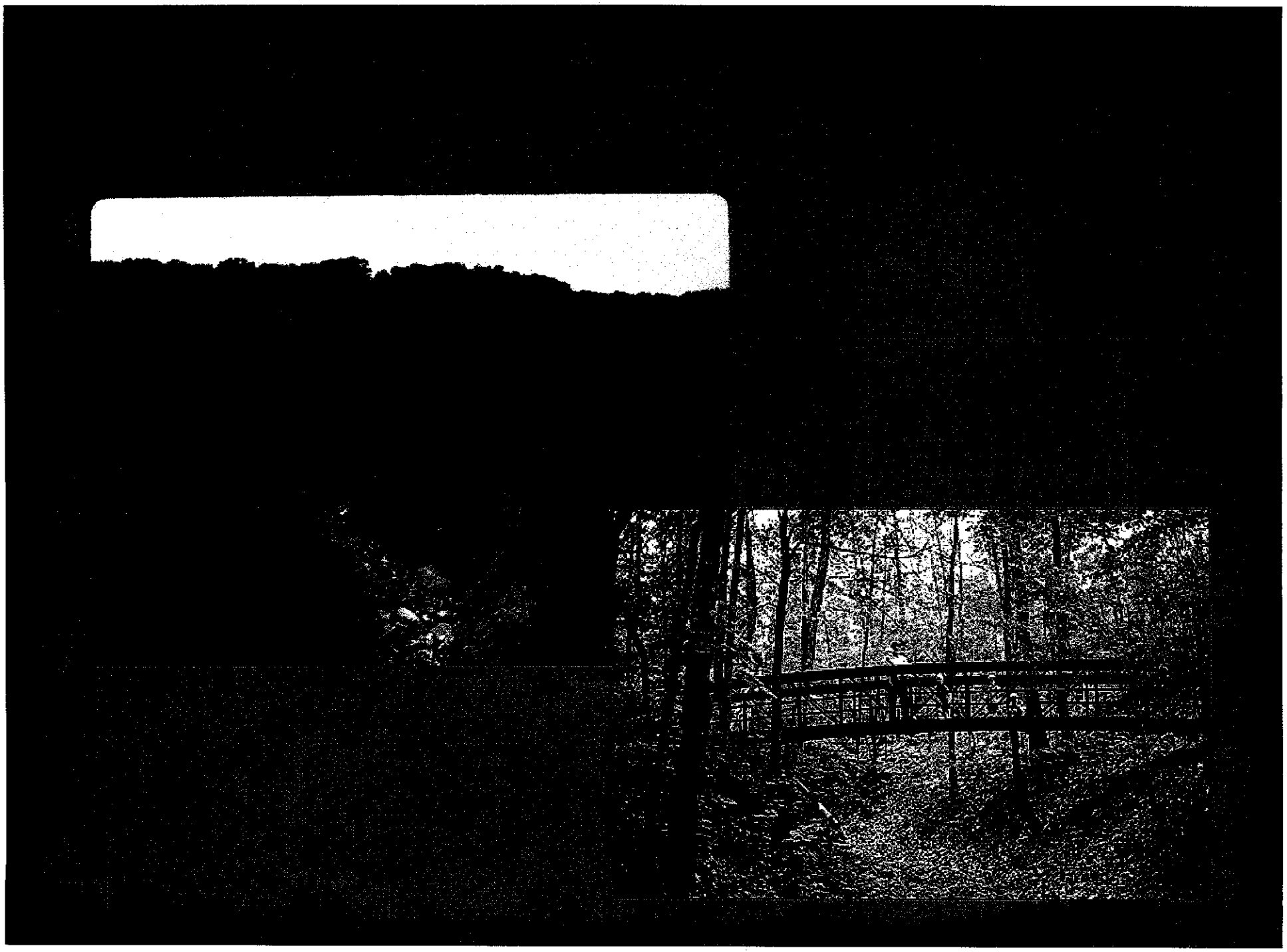

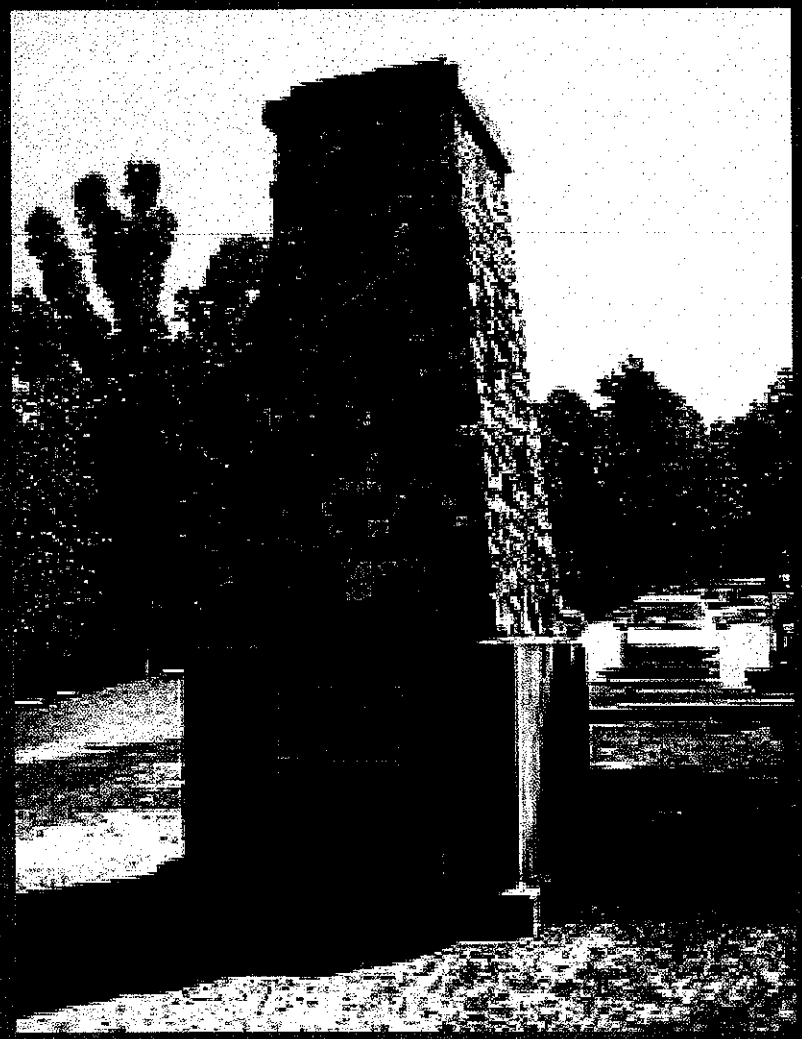

- Grave of Benjamin Crowley in Shiloh Cemetery at Crowley's Ridge State Park south of Paragould, Arkansas. The inscription reads "Benjamin Crowley - 1758-1842 - The man for whom Crowley's Ridge is named"

West Gulf Coastal Plain

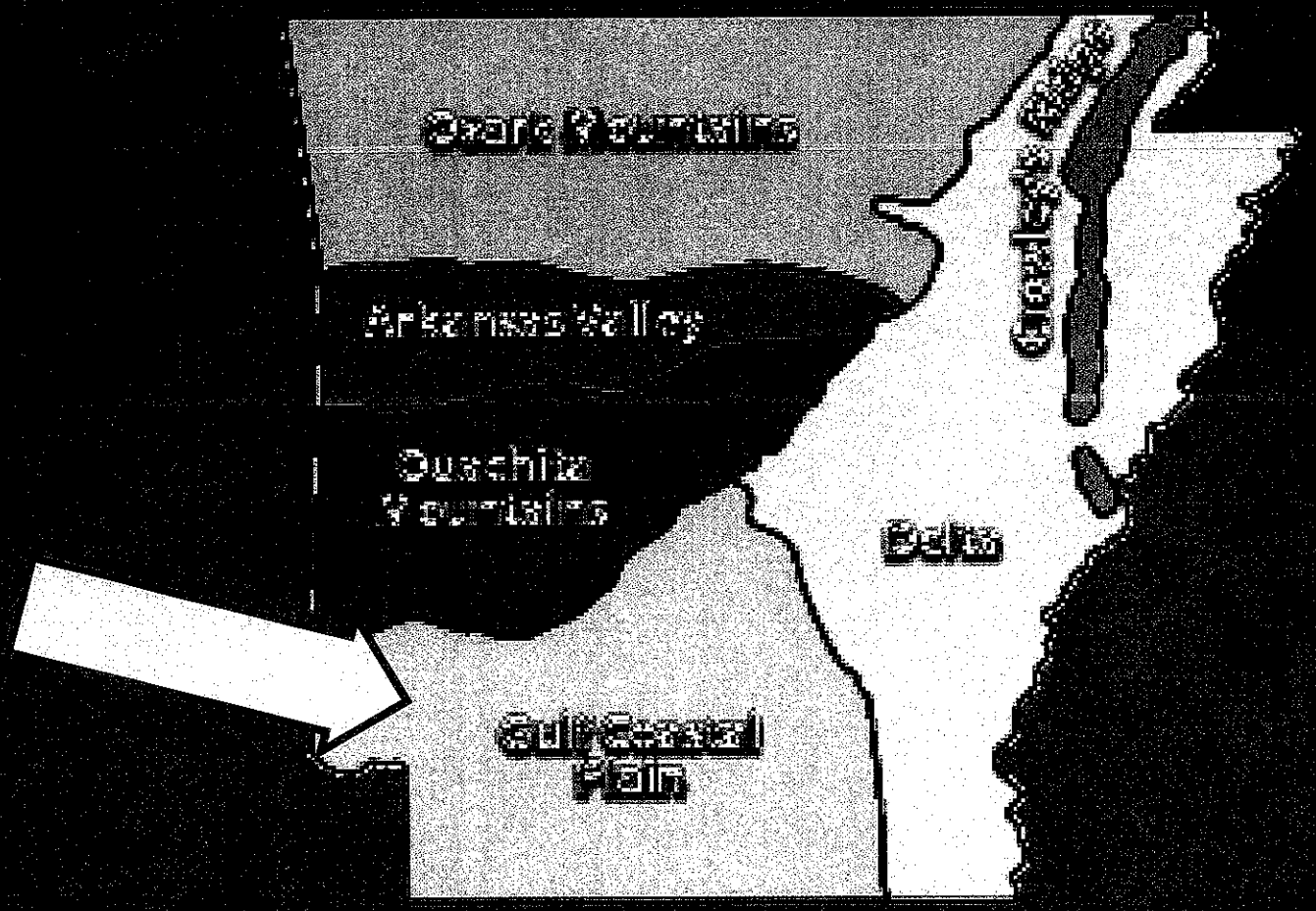

West Gulf Coastal Plain

- In the lowland Region
- Diamonds are found here at Crater of the Diamonds State Park
- Covers the southern part of the state and continues into Oklahoma, Texas, and Louisiana

Creater of Diamonds State Park

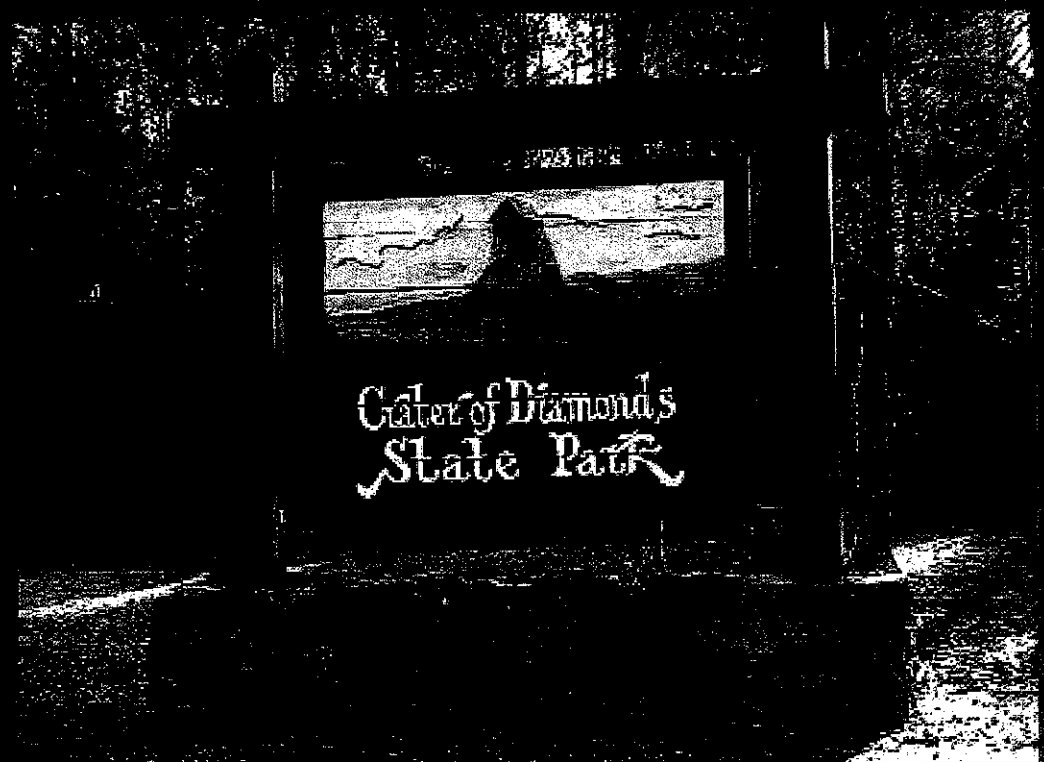

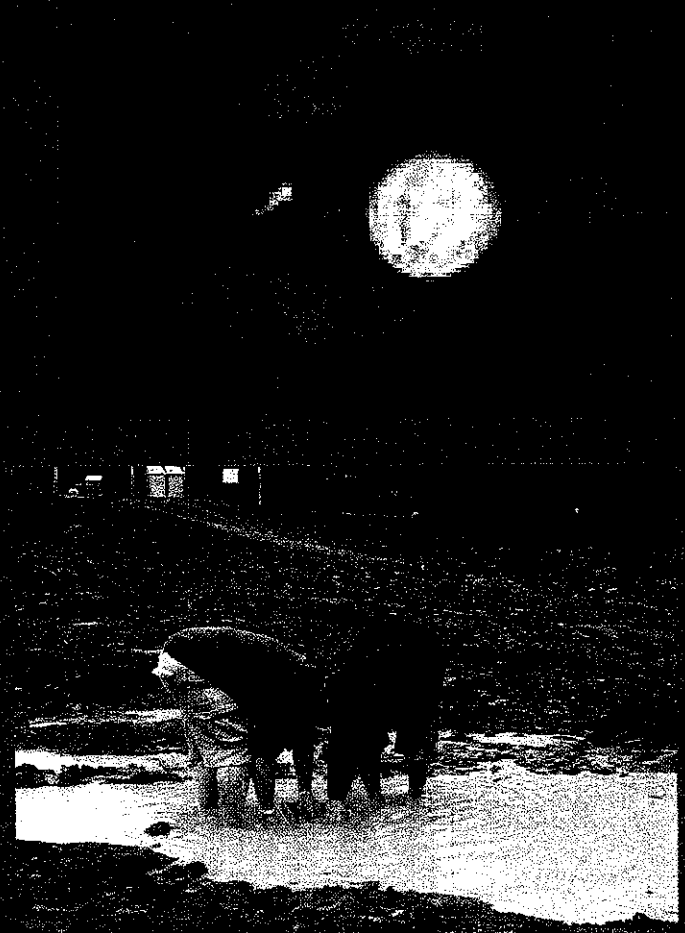

Green

Day 1

Name: _____

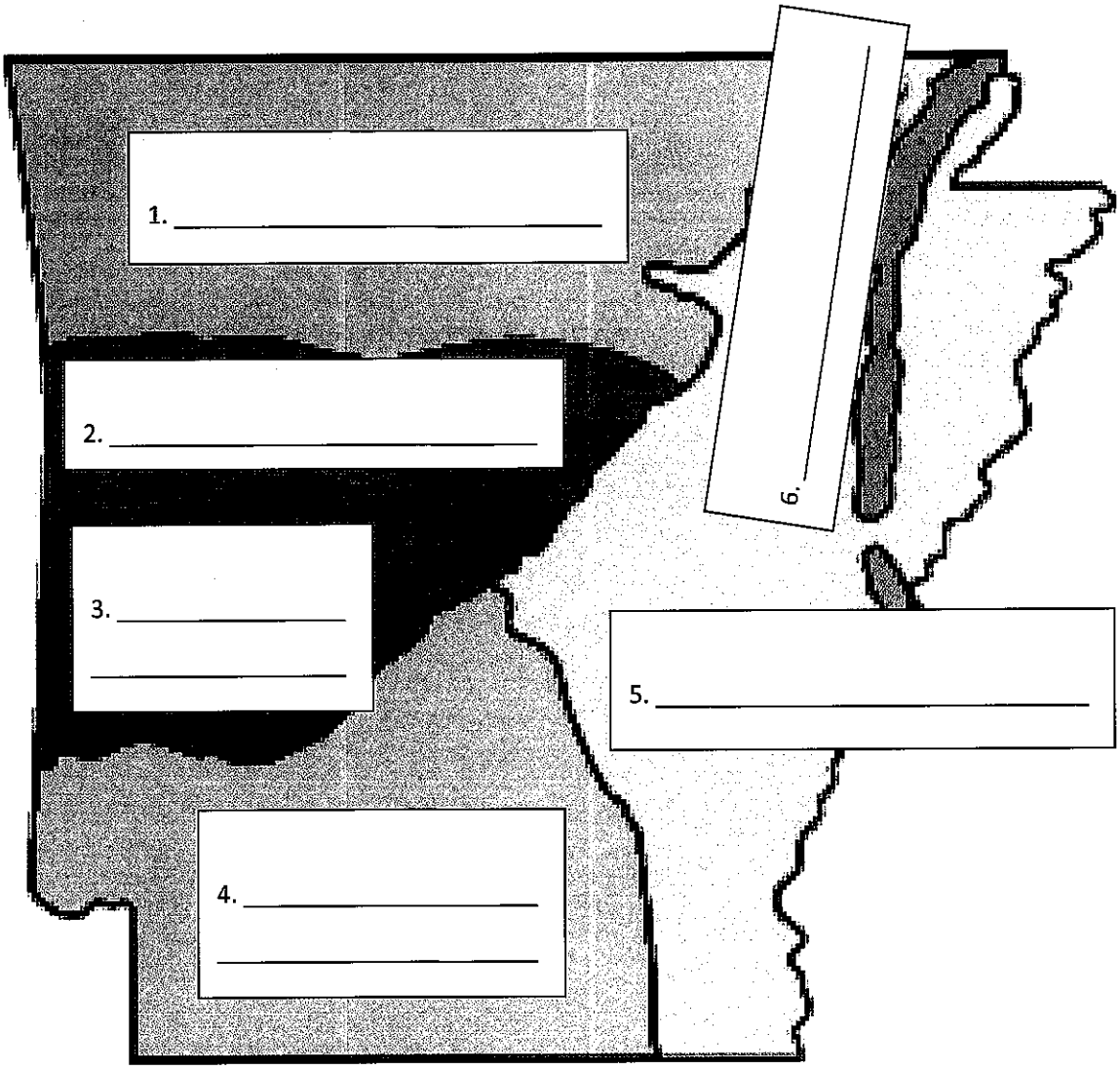

Word Bank:

Delta	Crowley's Ridge	Ouachita Mountains
Ozark Mountains	West Gulf Coastal Plain	Arkansas River Valley

Day 2

Name: _____ # _____

DIRECTIONS: Match the following terms to their descriptions. Choices will be used more than once.

A. Ozark Mountains	**B. Arkansas River Valley**	**C. Ouachita Mountains**
D. West Gulf Coastal	**E. Delta**	**F. Crowley's Ridge**

1. _____ Includes Magazine Mountain which is the highest point of the state.

2. _____ This is the smallest region in Arkansas.

3. _____ Diamonds are found in the state park in this region.

4. _____ This is the largest HIGHLAND region in Arkansas.

5. _____ This region has very rich soil that is good for farming.

6. _____ This region is made up of a narrow stretch of hills that rise 200 feet above surrounding plain.

7. _____ The mountains in this region run from east to west instead of north to south.

8. _____ This region is shaped by the longest river in the state, the Arkansas River.

9. _____ This region includes Mammoth Springs, one of the largest natural springs in the world.

10. _____ This region covers the southern part of the state and continues into Oklahoma, Texas, and Louisiana.

11. _____ This is the largest region in the state of Arkansas.

12. _____ Hot Springs National Park is in this region.

Day 3

Our Group's Tribe is _____

Each person is responsible for at least one item. If possible, divide the other items evenly among your teammates or work together on it.

1. Draw a picture, and write a complete sentence under your picture explaining or telling what it is.

2. Then sign your name under your sentence.

Items that you need to include on your paper:

Where in Arkansas did your tribe live?

What kind of houses did your tribe live in?

What kind of food did your tribe eat?

What kind of items did your tribe make?

What other interesting fact can you include about your tribe?

Day 4

Name_____

#_____

Our State's Symbols Quiz

1. What is the name of the state we live in? _____
   How would we abbreviate that? _____

2. What is our state's nickname? _____

3. What is the capital of our state? _____

4. What is our state bird? _____

5. What is our state flower? _____

6.

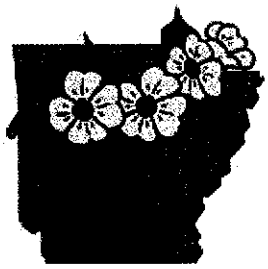

What is our state tree?

   a. Christmas Pine Tree
   b. Pine Cone Tree
   c. Sugar Pine Tree
   d. Loblolly Pine Tree

7. What is our state beverage? _____

8. What is our state mammal? _____

9.

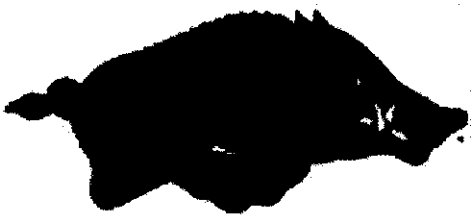

Why does our state flag have red, white and blue on it?
   a. It's Governor Beebe's favorite colors
   b. To remind Arkansans of Texas
   c. To associate the State with the U.S.A.
   d. All the other colors were taken

10. What do the 25 stars in the blue band on the flag represent?
    a. 25 is a lucky number
    b. The population of Arkansas is 25
    c. It was the 25th state admitted to the union
    d. There have been 25 famous people who were born in Arkansas

11. What is our state motto found on our state seal?
    a. We love to hike in Arkansas.
    b. The People are Awesome.
    c. The People Rule.
    d. Trust and Obey.

12.

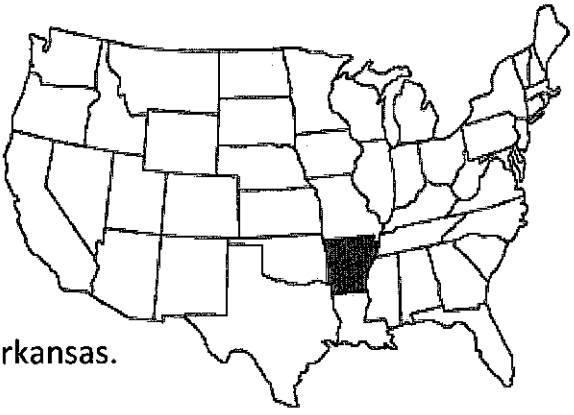

On the shield of the state seal are a steamboat, a plow, a beehive and a sheaf of wheat. These are symbols of Arkansas'_____
    a. industrial and agricultural wealth.
    b. love of the outdoors.
    c. passion for bee farming.
    d. education system.

13. Name at least 3 states that border Arkansas.

    1._____

    2._____

    3._____

    ***Bonus** if you can name the additional 3 states that also border Arkansas.

    4. _____

    5._____

    6._____

Day 5

Name: _____ # _____

Arkansas Indian Quiz

Draw an example of a Caddo home.

Draw an example of a Quapaw home.

What is one way the Quapaw people were different than the Osage people?

_____

_____

Match the following tribes to their description. Choices may be used more than once.

A. Quapaw B. Osage C. Caddo

1. _____ This tribe was war-like and had fire rituals.

2. _____ This tribe was known for being farmers and for trading salt.

3. _____ This tribe was known for making and decorating beautiful pottery and baskets.

4. _____ This tribe was "friendly" and their name meant "The Downstream People."

5. _____Arkansas got its name from this tribe.

6. _____This tribe was known for hunting and following animals as they moved.